Name:

Date:

Donut Pictograph

Tim recorded the number of donuts sold over five days.
Read the chart and answer the questions.

Day	Number of donuts sold
Monday	
Tuesday	
Wednesday	
Thursday	
Friday	

= 5 donuts

Answer the Questions

1. How many donuts did he sell on Thursday? _____
2. Which day did he sell the least donuts? _____
3. Which day did he sell the most donuts? _____
4. Which day did he sell 20 donuts? _____

Name:

Section:

Date:

Teacher:

Pictograph

A group of people voted for their favorite junk food.

Pizza	VOTE VOTE VOTE VOTE VOTE VOTE
Pasta	VOTE VOTE
Noodles	VOTE VOTE VOTE VOTE VOTE
French Fries	VOTE VOTE VOTE VOTE VOTE VOTE VOTE
Burger	VOTE VOTE VOTE VOTE VOTE

VOTE = 1 vote

1. How many people like pizza? _____

2. Which two food have same amount of votes? _____

3. Which has least votes? _____

4. Which is most loved by people? _____

5. Write the number of votes does french fries has? _____

KIDPID
www.kidpid.com

For personal and educational use only.
Download free worksheets from kidpid.com

Tally Marks

Q: Count the objects and write the tally marks and numbers in each box.

Count	Tally Marks	Number
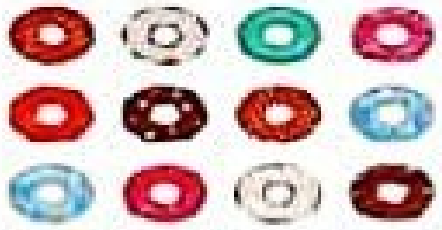		
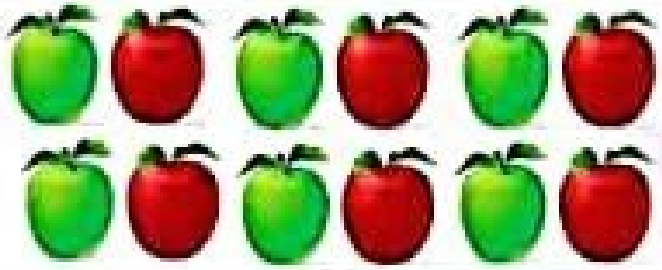		
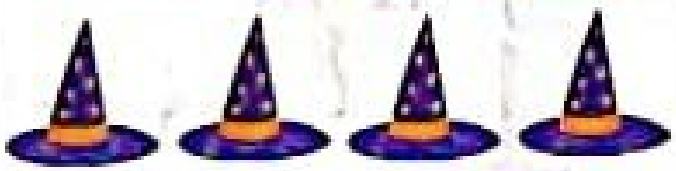		
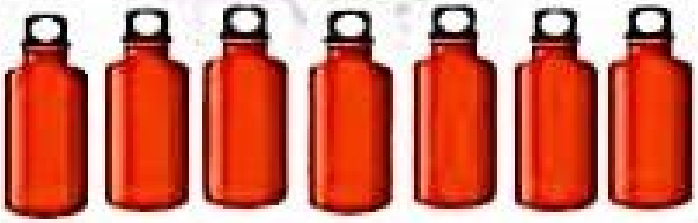		
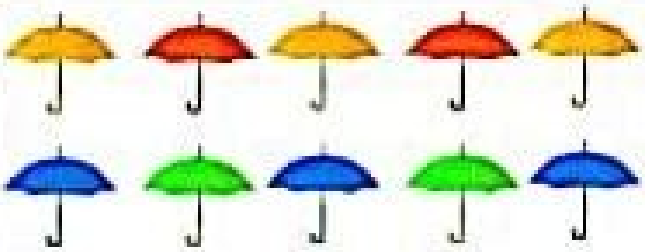		

Name Date

COUNT AND TALLY SHEET 3

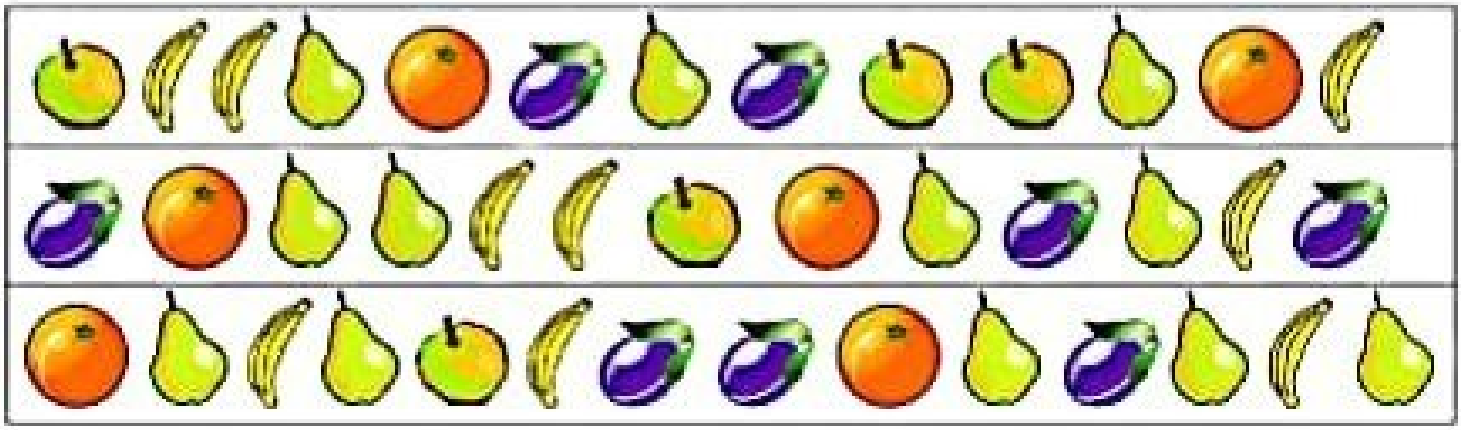

Count the number of fruit in each category and draw a tally for each one.
Tick them off as you count them.

	TALLY	NUMBER

How many more 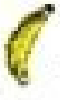 than 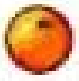 ? _____

Free Math sheets, Math games and Math help
K-12-SALAMANDER.COM