SNBP INTERNATIONAL & Sr. SECONDARY SCHOOL, CHIKHALI, PUNE
Affiliation No. 1130703
PT IV 2024-25

GRADE: II	SUBJECT: ENVIRONMENT SCIENCE		DATE: 12.03.25	TIME: 2HRS	MARKS: 40

QI. Fill in the blanks with the help of words given in the bracket.
(congestion, special, carpooling , spherical, shearing)

(5Q X 1M = 5M)

1. Planet Earth is spherical.

2. Use of one vehicle by many people going to the same place is called carpooling.

3. Igloo is a special type of house.

4. When there is heavy traffic on road, it is called congestion.

5. **shearing** is the process of removing wool from sheep.

QII.Match the following:

(5Q X 1M = 5M)

'A'	'B'
1.silk	a. sweaters
2. chimneys	b. today
3.bullock cart	c. natural fiber
4. winter cloth	d. remove smoke
5.present day	e. transport in village

QII Write whether the statements are true or false.

(5Q X 1M = 5M)

1. Using public transport helps to reduce air pollution. True

2. December is the first month of the year. False
3. Multi-storey houses are built mainly in villages. False
4. Polyester is a man-made fabric. True
5. Air pollution leads to breathing and health problems. True

QIV Name the following.

(4Q X 1M = 4M)

1. Any two means of water transport.

Ans: i) Ship

ii) ferry.

2. Any two planets in our solar system

Ans: i) Mars

ii) Earth

3. Any two things which protect us from rain.

Ans: i) Raincoat

ii) Umbrella

4. Two parts of house.

Ans: i) Doors

ii) Windows

QV. Answer the following questions in one sentence each.

(5Q x1M = 5M)

a) Which machine is used to weave and make clothes?

Ans: Loom is used to weave and make clothes.

b) Which part of the house is suitable for playing football?

Ans: Lawn is suitable for playing football.

c) In which direction does the sun rises?

Ans: Sun rises in East direction.

d) Which is the most expensive means of transport?

Ans: Aeroplane is the most expensive means of transport.

e) What is the planet known as the 'Red planet' in our solar system?

Ans: Mars is known as the 'Red planet' in our solar system.

QVI) Answer the following questions.

(4Q X 2M = 8M)

a) Write any two causes of traffic jams in our country?

Ans: i. Too many use of vehicles

ii. Not following traffic rules

b) How can you find directions with the help of the sun?

Ans: 1) The direction in which sun rises is the east direction (E).

2) The direction in which sun sets is the wast direction (W).

c) Why are slanting roofs important for stilt house?

Ans: Slanting roofs are important for stilt houses because these roofs do not allow water to get collected on them.

d) How is cotton cloth produced?

Ans: Cotton bolls are collected from the cotton plant. Cotton threads are made by the process of spinning. With the help of looms, cotton threads are woven to make cotton cloth.

QVII) Identify the given picture & write their names.

(4Q X 1M = 4M)

a)

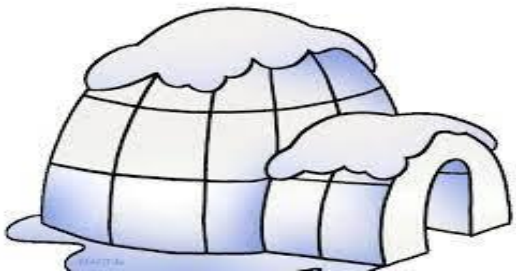

igloo

b)

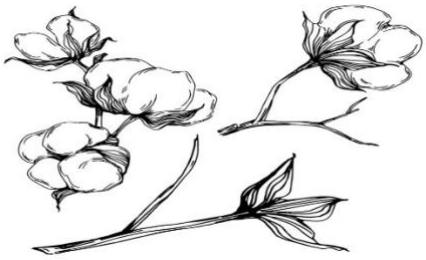

cotton balls

b)

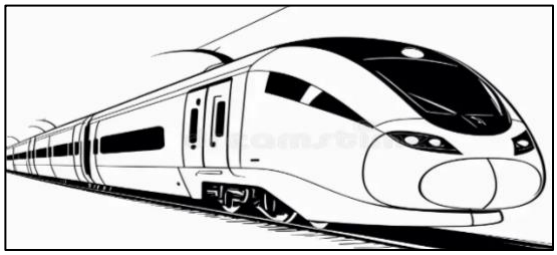

metro train

d)

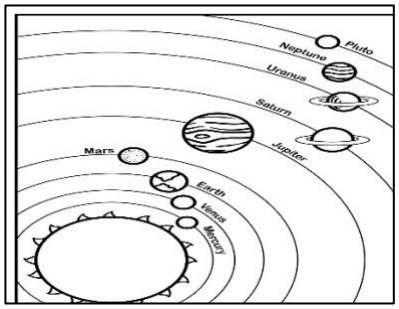

solar system

QVIII)

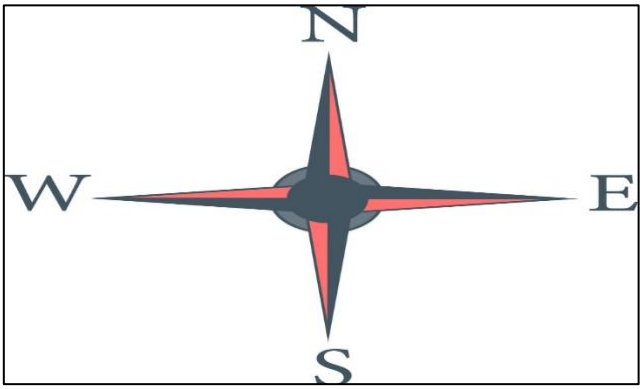

A) Label the directions.

B) Draw any one means of road transport and label it. **(1Q X 2M = 2M)**