SNBP International & Senior Secondary School, Chikhali, Pune.

Affiliation No. 1130703

Academic session 2024-25

Revision Worksheet PT3

Subject: Maths

GRADE 1

NAME:_____ DATE: _____

CLASS: I

QA. **Subtracting using number line:**

1.

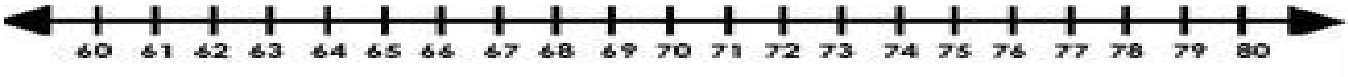

78 - 7 = ☐

2.

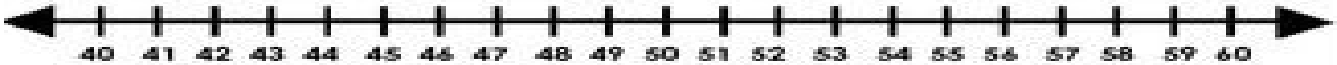

59 - 9 = ☐

QB. **Solve the following:**

	T	O
	8	9
−	5	4

	T	O
	8	9
−	6	8

	T	O
	9	6
−	4	5

	T	O
	7	6
−	2	6

QC. **Solve the following using regrouping:**

a)

	T	O
	9	4
−	3	8

	T	O
	7	4
−	5	7

	T	O
	9	5
−	6	8

	T	O
	5	2
−	3	5

	T	O
	8	4
−	5	6

QD. **Fill in the blanks: (thumb, cubit, down, foot span, more than)**

a) Hand span is the distance from the tip of the _____ to the tip of the little finger.

b) A pitch for cricket can be measured in _____.

c) Distance from the tip of the middle finger to the elbow is _____.

d) A cubit is _____ hand span.

e) The balance goes _____ if the object is heavy.

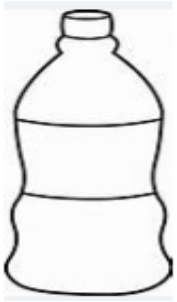

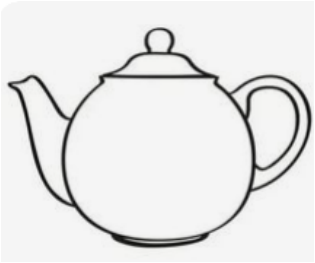

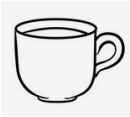

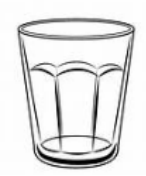

QE. **Look at the images and answer the following:**

a) Which container holds the most water? _____

b) Which container holds the least water? _____

QF.**Look at the notes and write their value in the box with the rupee symbol ₹:**

a) 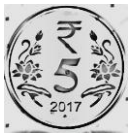

b) 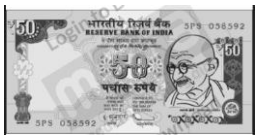

b) 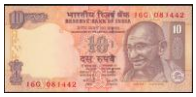

d) 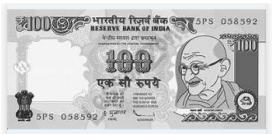

Write T for True and F for False:

a) Soham can buy cupcake of ₹ 10 with 1 coin of ₹ 10. _____

b) Indian currency is denoted by the symbol ₹ _____

c) Ram has 5 notes of ₹10 that means he has ₹ 100 _____

d) There is ₹ 100 note in Indian currency. _____