SNBP International & Senior Secondary School, Chikhali, Pune.
Affiliation No. 1130703
Academic session 2024-25
TERM-4 Class Test 12
Subject: Maths

Grade - 1

Name : _____ Date : _____
Class : _____ Div : _____ LESSON-12 Handling Data
Prepared by : Swati S

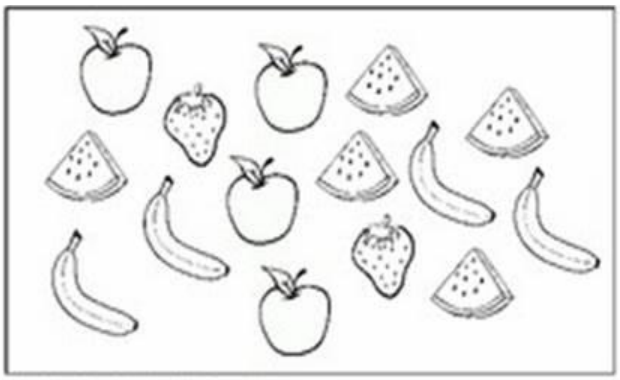

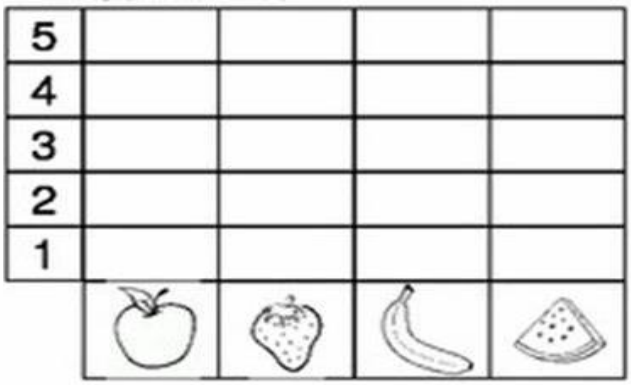

A. Colour the number of blocks in each column matching the number of each food item That you see in the picture. **(4 M)**

B. look at the table and blocks, count the emotion blocks and write the number of blocks. (5M)

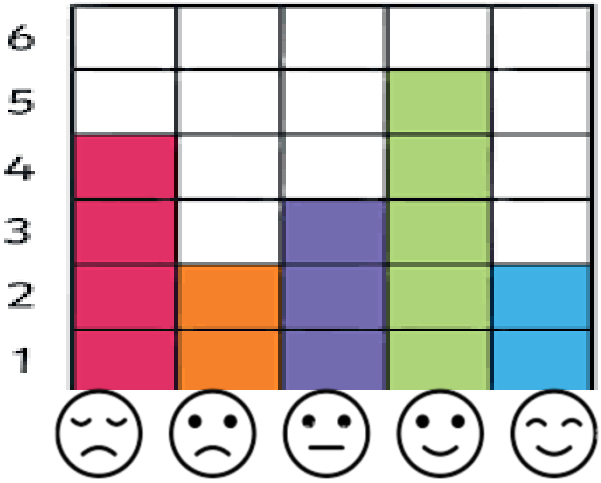

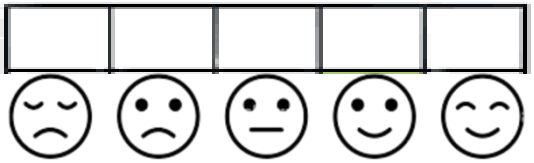

B.Use the graph to answer the questions. **(4 M)**

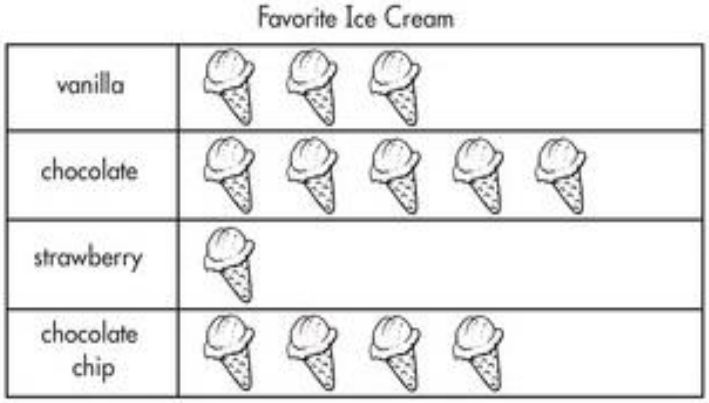

1. How many students like chocolate ice cream ?
Ans - _____

2. How many students like vanilla ice cream ?
Ans - _____

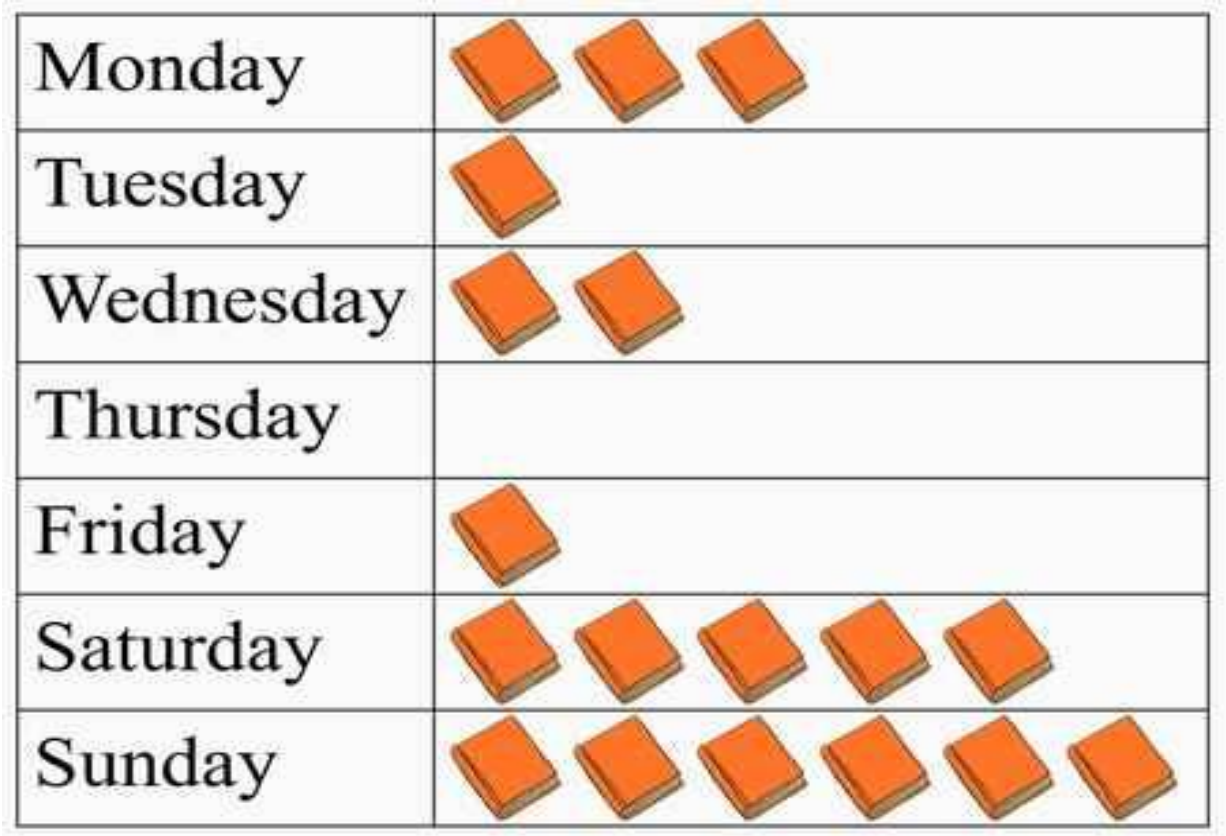

Q. C Read the pictograph of books. Per day how many books are collected? (7M)
Count the number of books according to day and complete the table using Tally marks.

Day	Tally
Monday	
Tuesday	
Wednesday	
Thursday	
Friday	
Saturday	
Sunday	