SNBP International & Senior Secondary School, Chikhali, Pune.
Affiliation No. 1130703
Academic session 2024-25

GRADE 1

PT – 4 CLASS TEST - 11

NAME:_____ DATE: _____
CLASS:_____ DIV :_____ SUBJECT: MATHS
Prepared By: Swati S. LESSON- L. 11 - Shapes and Patterns

QA. Fill in the blanks. (Equal, sphere) **(2 Marks)**

1. A square has 4 _____ sides and corners.
2. I can roll ,I have no sides, I am _____.

B. Complete the pattern. **(3 Marks)**

1 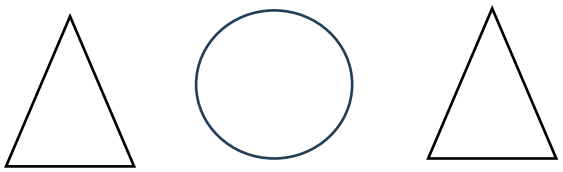 _____ _____

2. 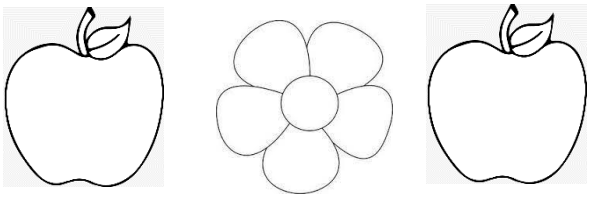 _____ _____

3. 20, 20, 50, ____ , _____ , _____

C. Match each picture to its name. **(5 Marks)**

1. 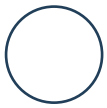
2. 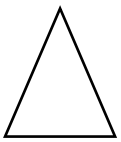
3. 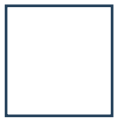
4. 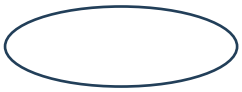
5. 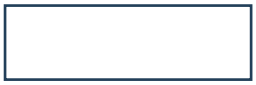

a. Triangle

b. Oval

c. Circle

d. Rectangle

e. Square

D. Tick the shape missing from the given patterns. **5 Marks.**

1.

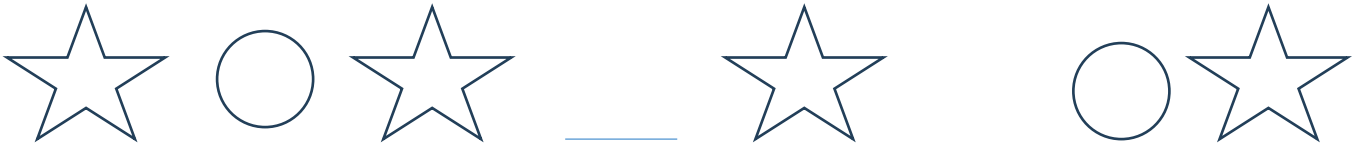

2.

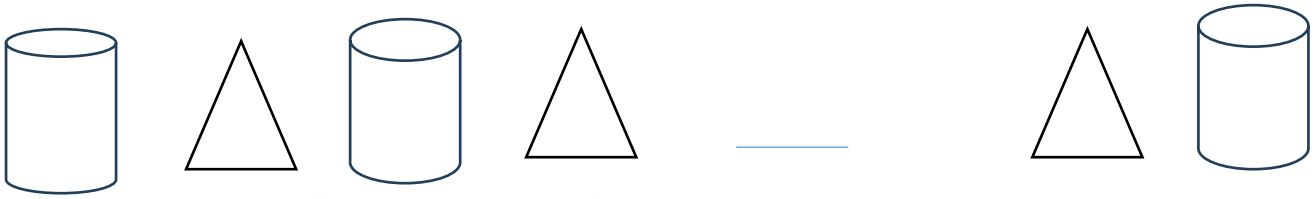

3.

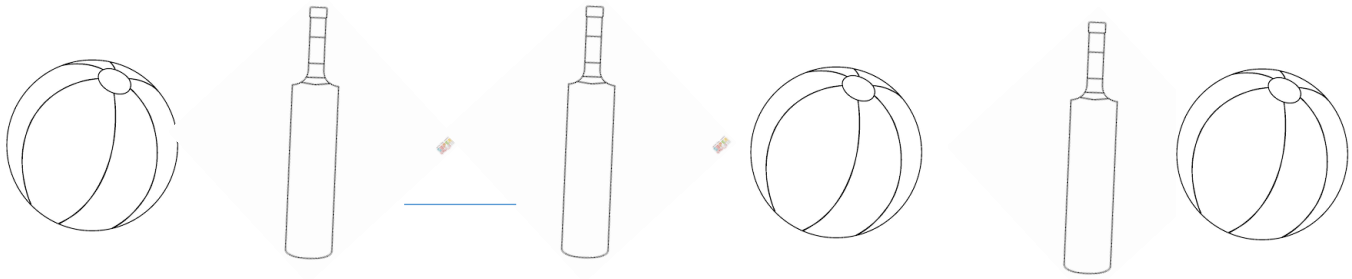

4.

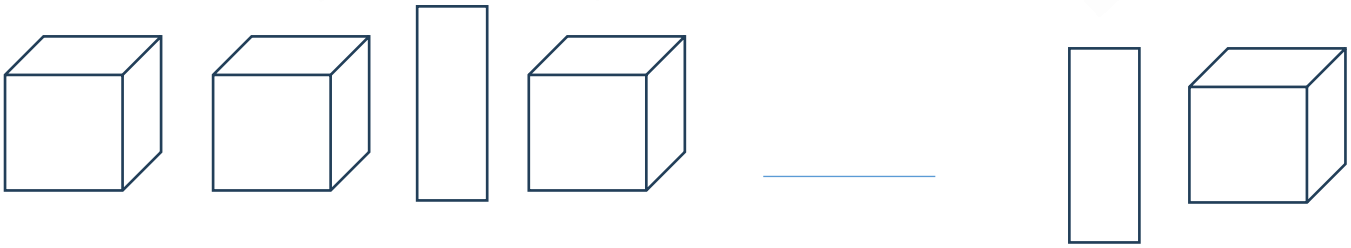

5.

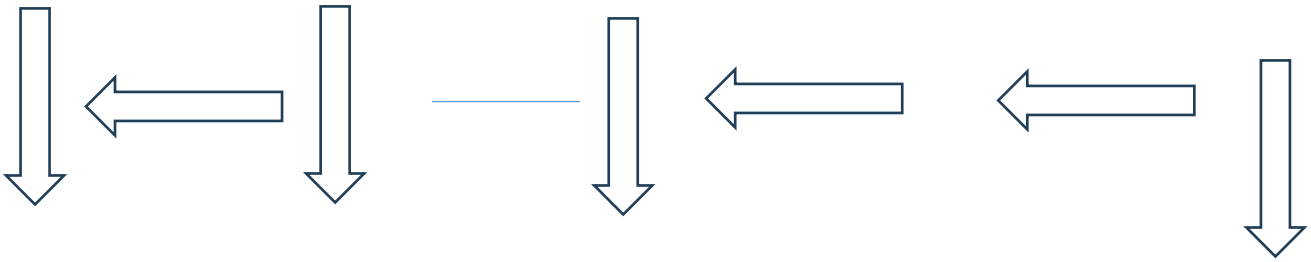

E. What shapes are they describing. **(5 Marks)**

1. My shape has 1 corner , 1 flat surface and a curved surface.

   Draw the shape

2. My shape has no sides, no corners.

Draw the shape.

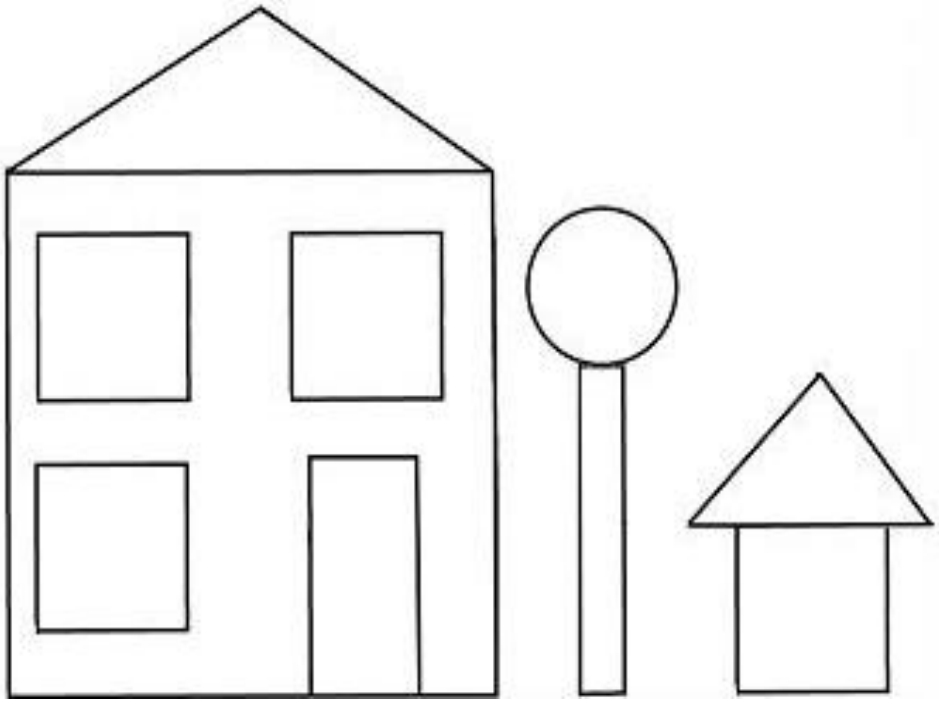

F. Look at the picture and answer the following picture

1. How many **Triangle** are there in the picture. _____
2. How many **Square** are there in the picture. _____
3. How many **Circle** are there in the picture. _____
4. How many **Rectangle** are there in the picture. _____